# 1 Exercises

## 1.1 Exercise

What fraction is represented by the figure?

1. 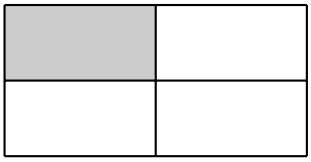 $\frac{\quad}{\quad}$

2. 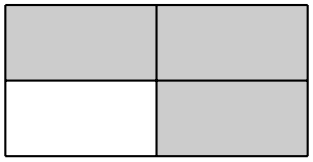 $\frac{\quad}{\quad}$

3. 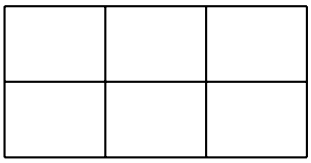 $\frac{\quad}{\quad}$

4. 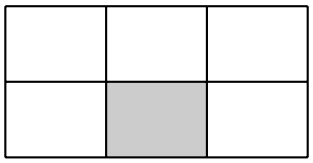 $\frac{\quad}{\quad}$

5. 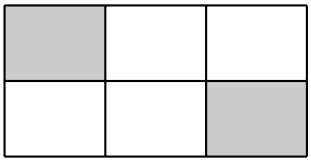 $\frac{\quad}{\quad}$

6. 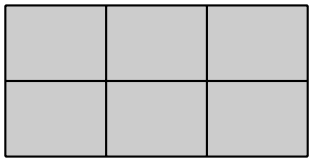 $\frac{\quad}{\quad}$

7. 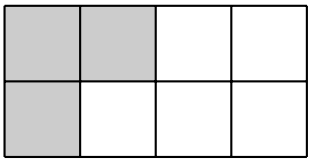 ___

8. 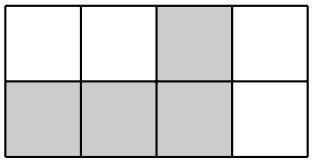 ___

9. 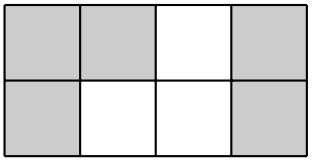 ___

10. 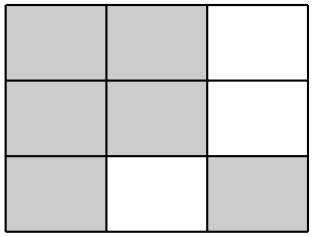 ___

11. 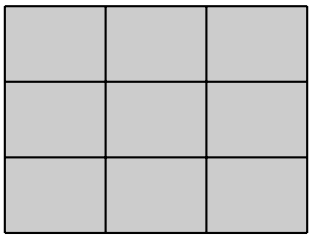 ___

12. 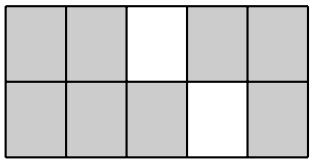 ___

13. 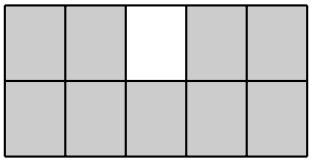 ___

14. 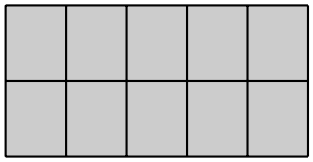 ___

15. 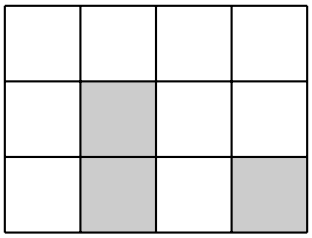 ____

16. 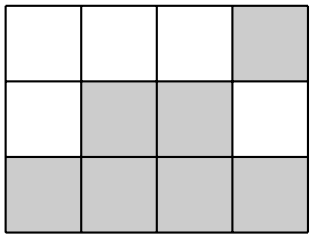 ____

17. 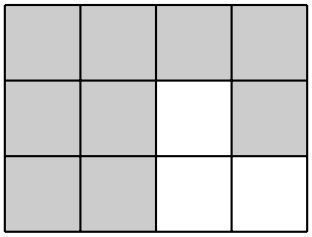 ____

18. 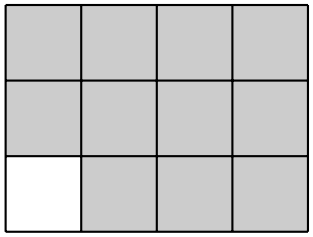 ____

19. 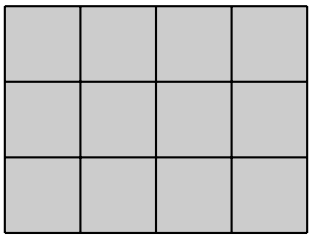 ____

20. 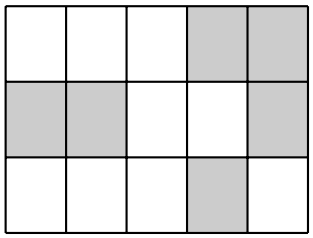 ____

21. 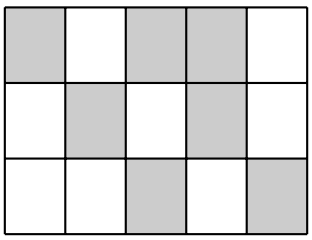 ____

22. 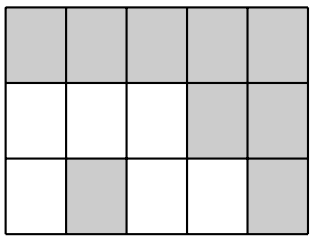 ____

23.

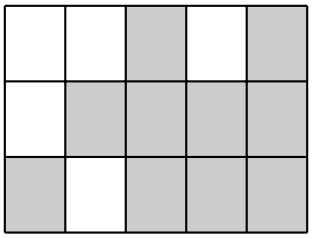

24.

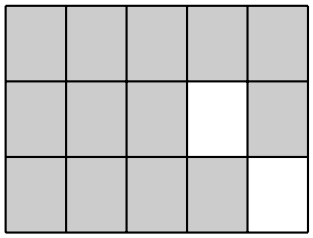

25.

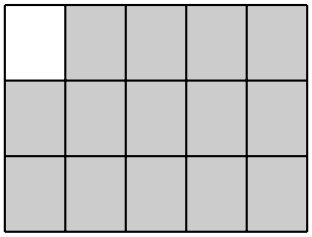

26.

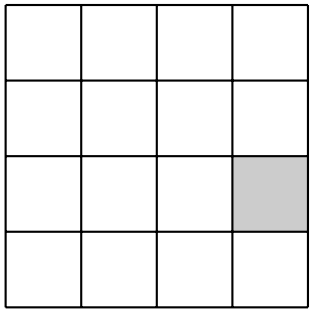

27.

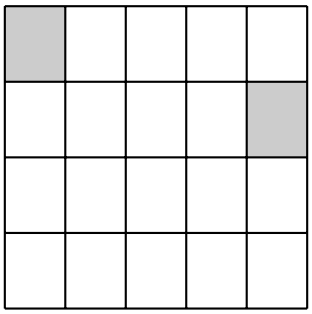

28.

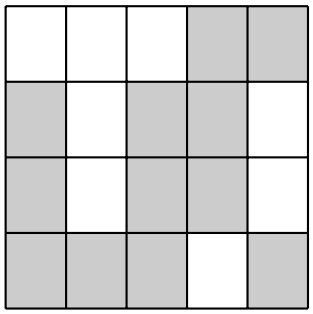

29.

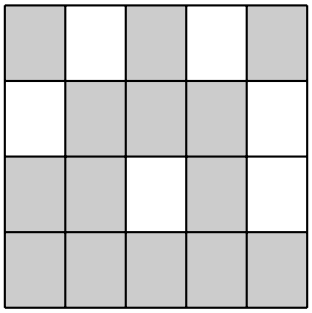

30.

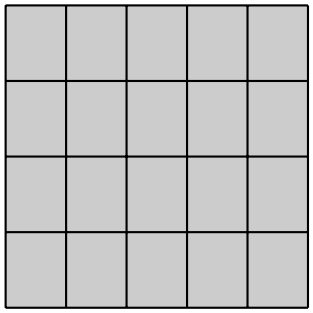

31.

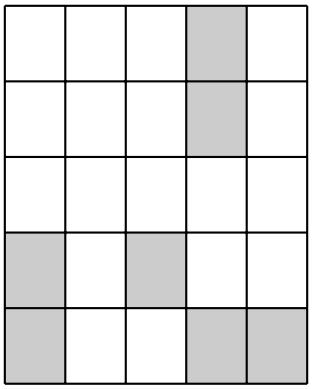

____

32.

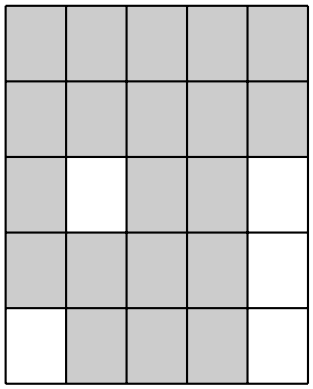

____

# 2 Answers

## 2.1 Exercise

What fraction is represented by the figure?

1.

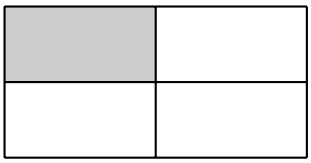

$\frac{1}{4}$

2.

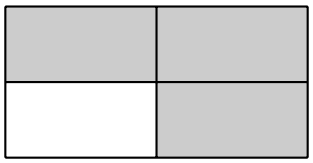

$\frac{3}{4}$

3.

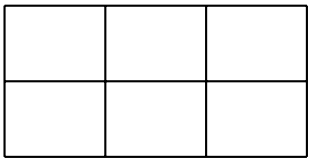

$\frac{0}{6}$

4.

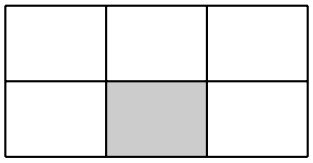

$\frac{1}{6}$

5.

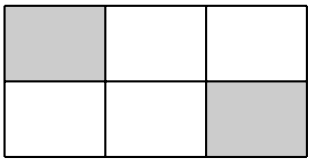

$\frac{2}{6}$

6.

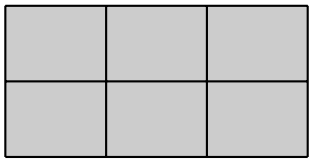

$\frac{6}{6}$

7.

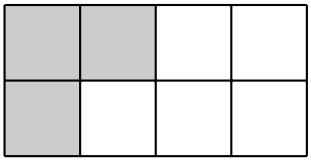

$\frac{3}{8}$

8.

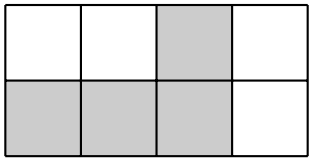

$\frac{4}{8}$

9.

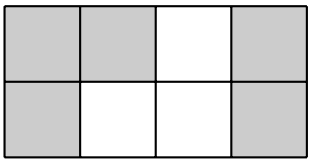

$\frac{5}{8}$

10.

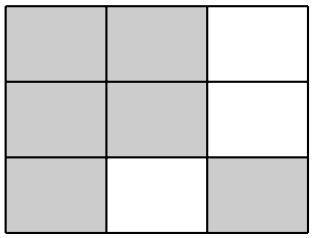

$\frac{6}{9}$

11.

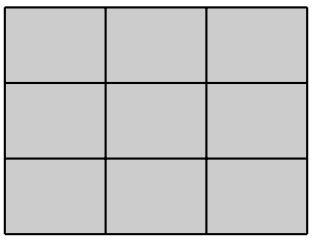

$\frac{9}{9}$

12.

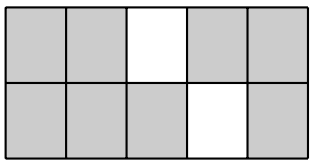

$\frac{8}{10}$

13.

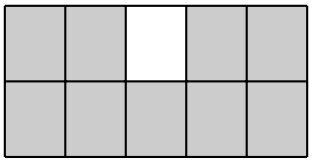

$\frac{9}{10}$

14.

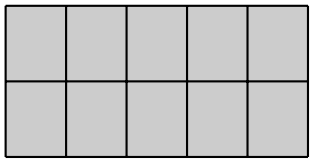

$\frac{10}{10}$

15.

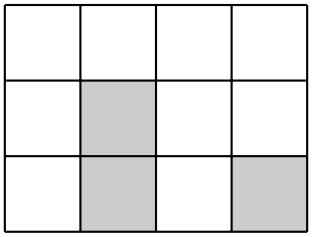

$\frac{3}{12}$

16.

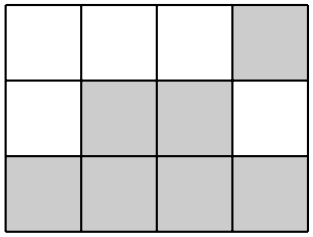

$\frac{7}{12}$

17.

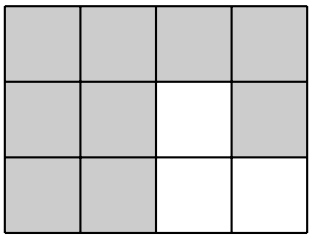

$\frac{9}{12}$

18.

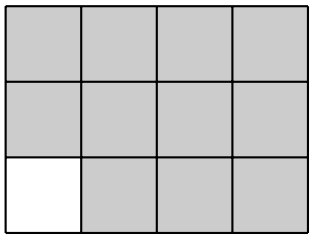

$\frac{11}{12}$

19.

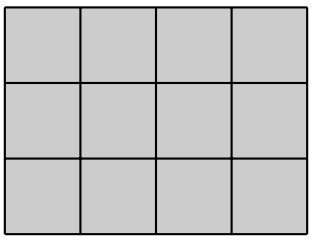

$\frac{12}{12}$

20.

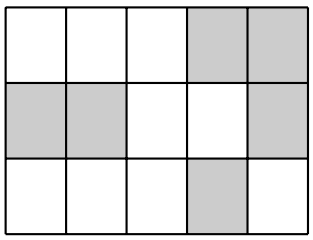

$\frac{6}{15}$

21.

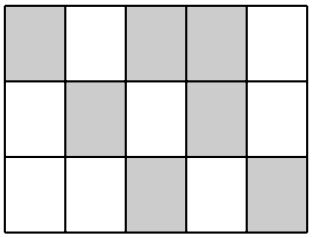

$\frac{7}{15}$

22.

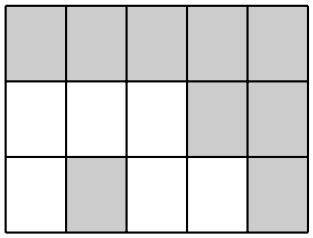

$\frac{9}{15}$

23.

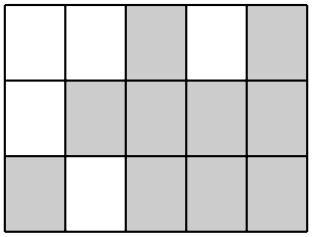

$\frac{10}{15}$

24.

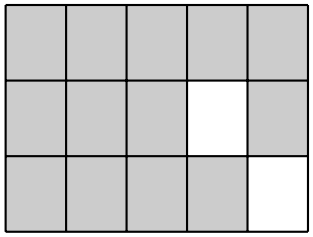

$\frac{13}{15}$

25.

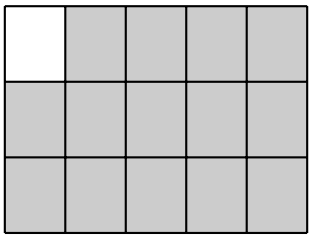

$\frac{14}{15}$

26.

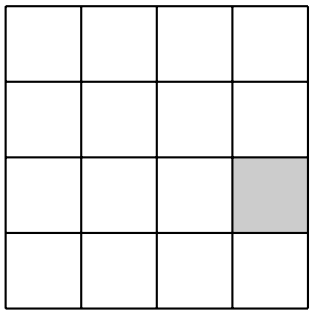

$\frac{1}{16}$

27.

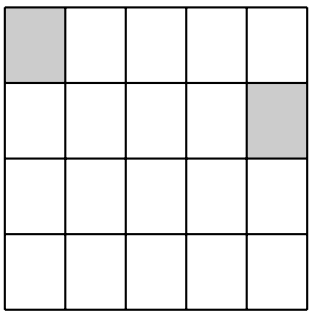

$\frac{2}{20}$

28.

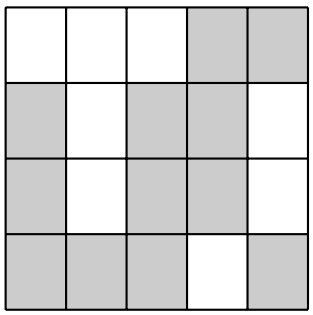

$\frac{12}{20}$

29.

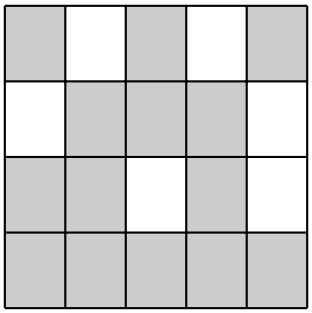

$\frac{14}{20}$

30.

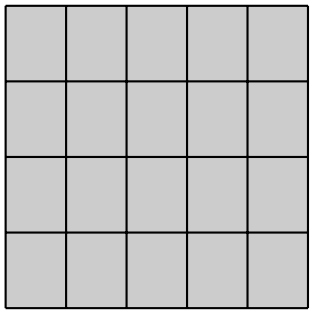

$\frac{20}{20}$

31.

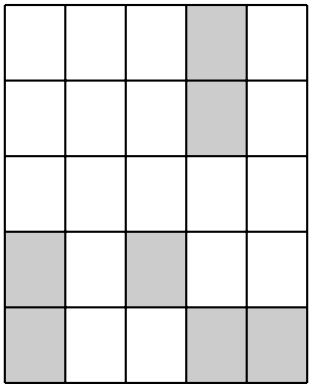

$\frac{7}{25}$

32.

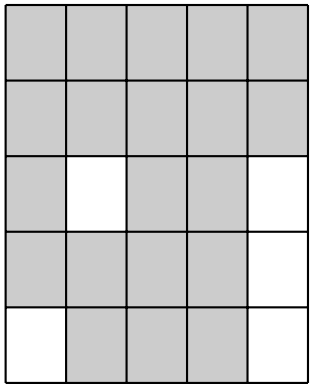

$\frac{20}{25}$