1 Exercises

1.1 Exercise

Shade the diagram to represent the fraction.

1.

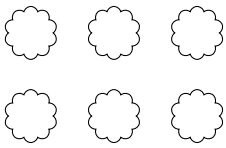

$\frac{4}{6}$

2.

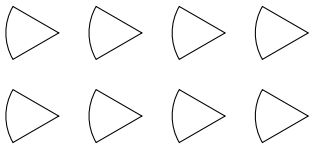

$\frac{5}{8}$

3.

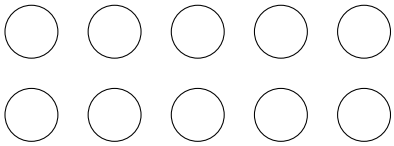

$\frac{9}{10}$

4.

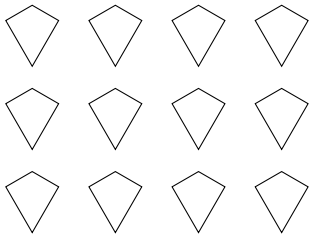

$\frac{5}{12}$

5.

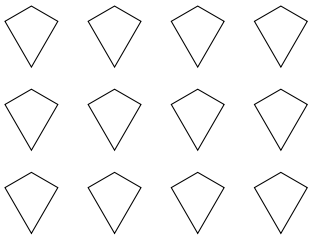

$\frac{8}{12}$

6.

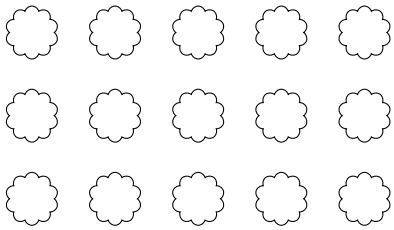

$\frac{6}{15}$

7.

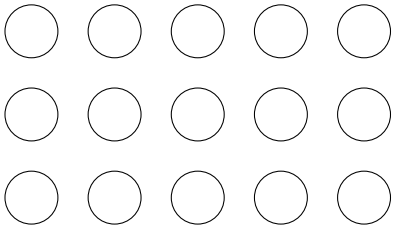

$\frac{15}{15}$

8.

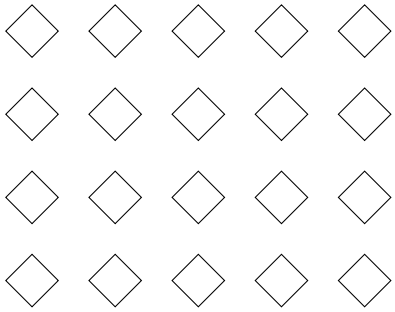

$\frac{11}{20}$

9.

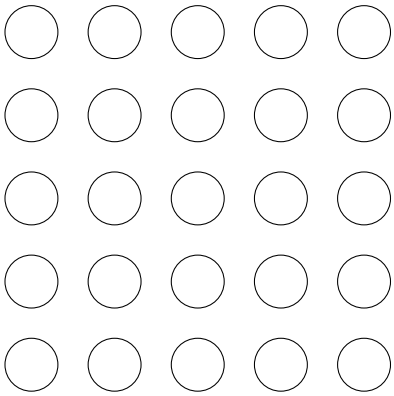

$\frac{19}{25}$

2 Answers

2.1 Exercise

Shade the diagram to represent the fraction.

1.

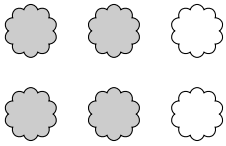

$\frac{4}{6}$

2.

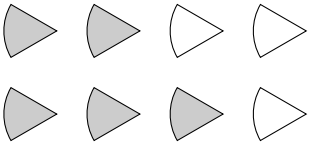

$\frac{5}{8}$

3.

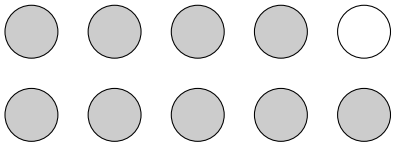

$\frac{9}{10}$

4.

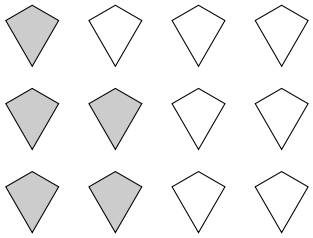

$\frac{5}{12}$

5.

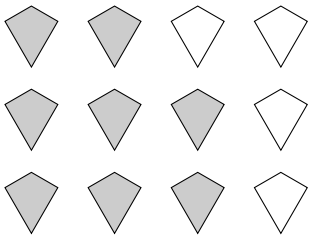

$\frac{8}{12}$

6.

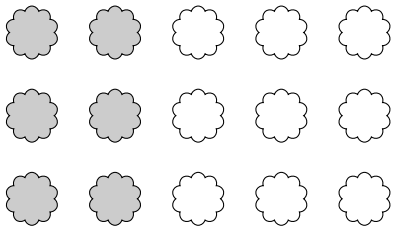

$\frac{6}{15}$

7.

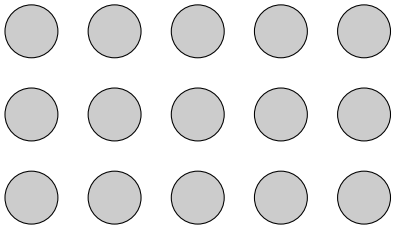

$\frac{15}{15}$

8.

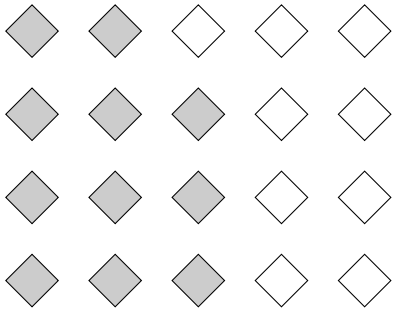

$\frac{11}{20}$

9.

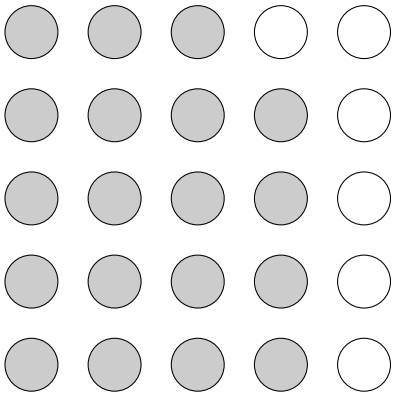

$\frac{19}{25}$